Grade 8 Technology Worksheet

<u>Drawing: copying</u>
Isometric drawing 1

1. Copy the following isometric drawings. [8x5 marks]

1.1 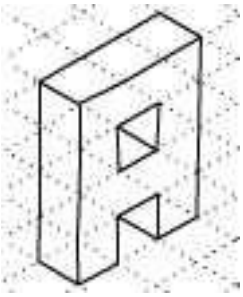	1.2 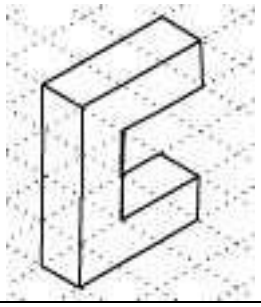
1.3 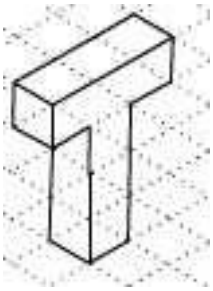	1.4 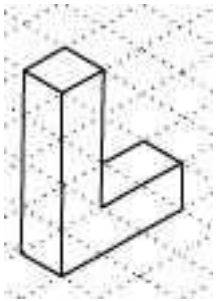
1.5 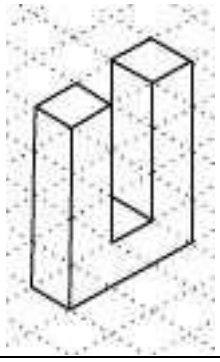	1.6 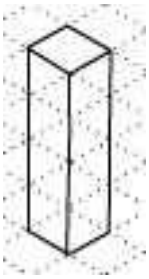
1.7 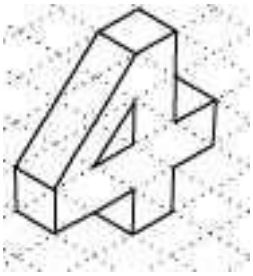	1.8 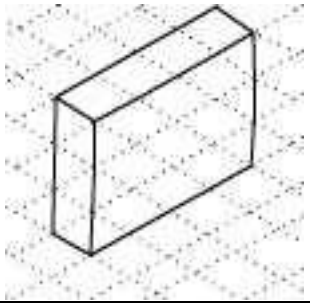

[40 marks]

Grade 8 Technology Worksheet

Suggested Solutions

Question number	Possible marks	Answers
1	40 marks [8x5 marks]	Mark negatively. Look at accuracy and neatness. 1.1 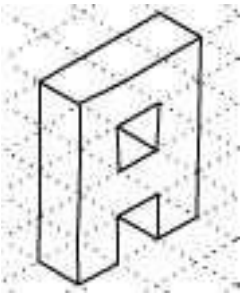 1.2 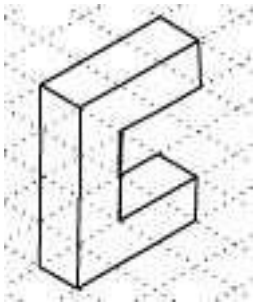 1.3 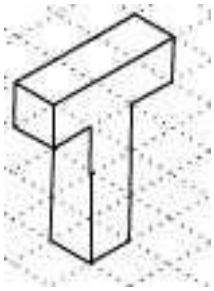 1.4 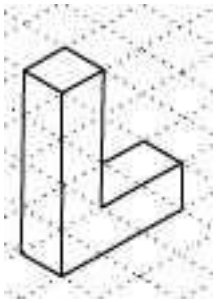 1.5

Grade 8 Technology Worksheet

		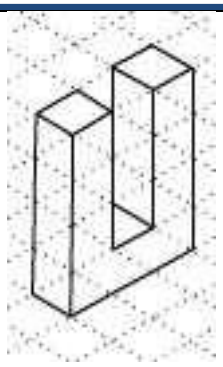 1.6 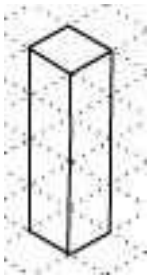 1.7 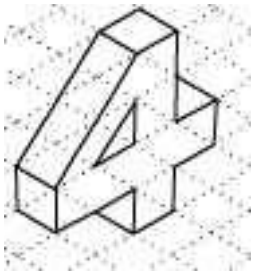 1.8 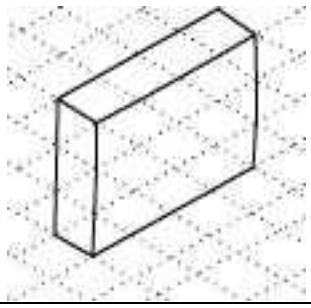

[40 marks]