Grade 8 Technology Worksheet

Design 3

Isometric test

1.

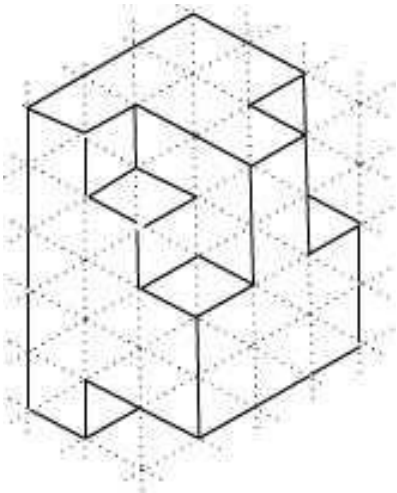

Reproduce the figure on a grid. Use a ruler. [5 marks]

2.

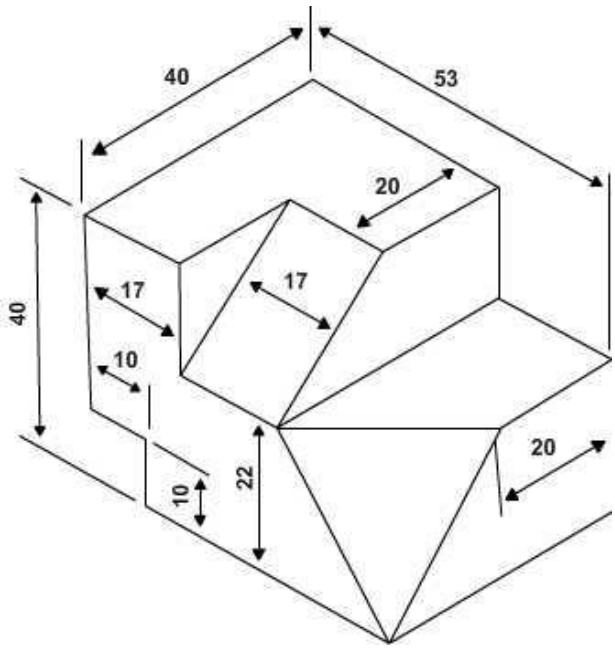

Copy this isometric view of a gauge, using the given dimensions. Remember to draw an isometric box! Print the title "Gauge" beneath your drawing.

[20 marks]

[25 marks]

Grade 8 Technology Worksheet

Suggested Solutions

Question number	Possible marks	Answers
1	5 marks	Mark for accuracy and neatness. Mark negatively. 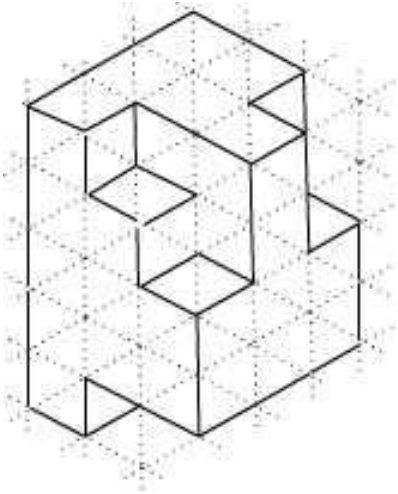
2	20 marks	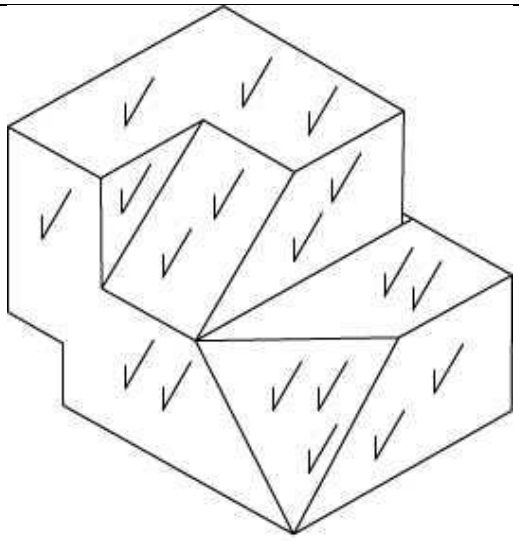 GAUGE (- 1 mark not in capital letters)

[25 marks]