Grade 8 Technology Worksheet

Design 2

Isometric test 1

1.

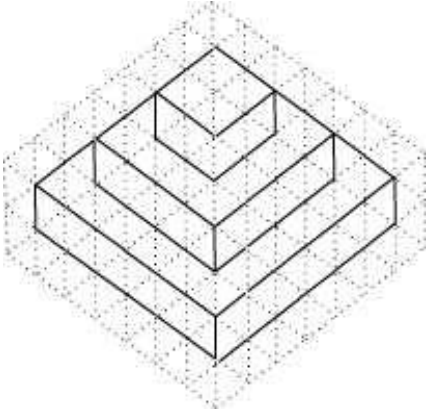

Reproduce the figure on a grid. Use a ruler. [5 marks]

2.

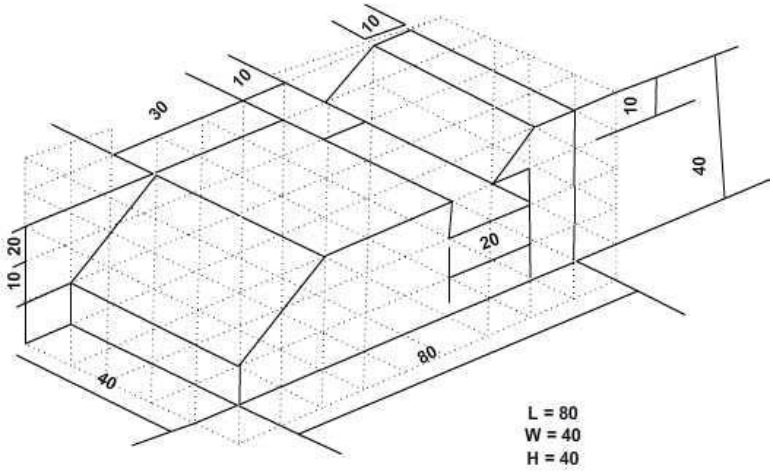

Redraw the figure, using the necessary instruments. Remember to draw an isometric box!

[30 marks]

[35 marks]

Grade 8 Technology Worksheet

Suggested Solutions

Question number	Possible marks	Answers
1	5 marks	Mark for accuracy and neatness. Mark negatively. 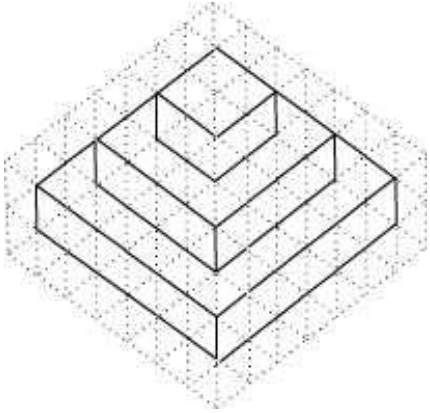
2	30 marks	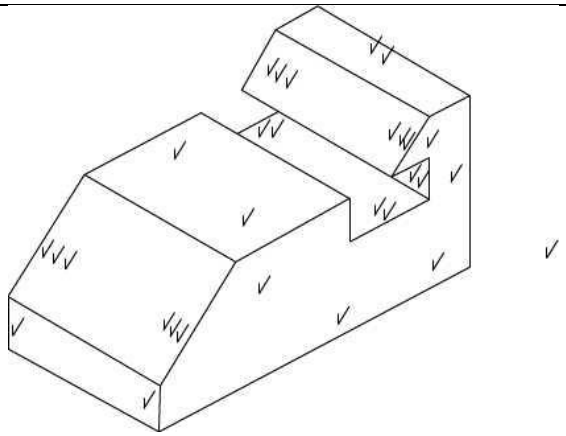

[35 marks]